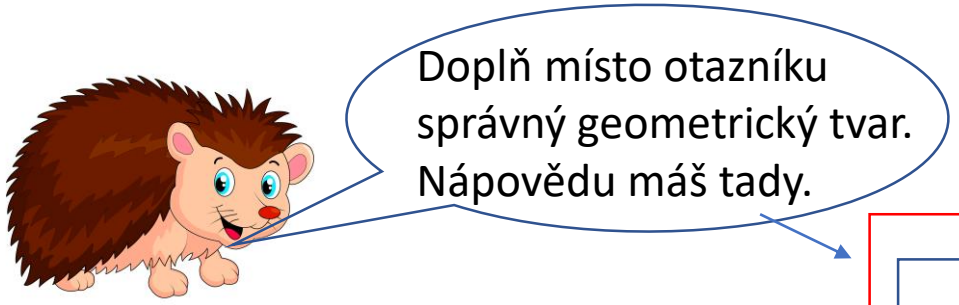

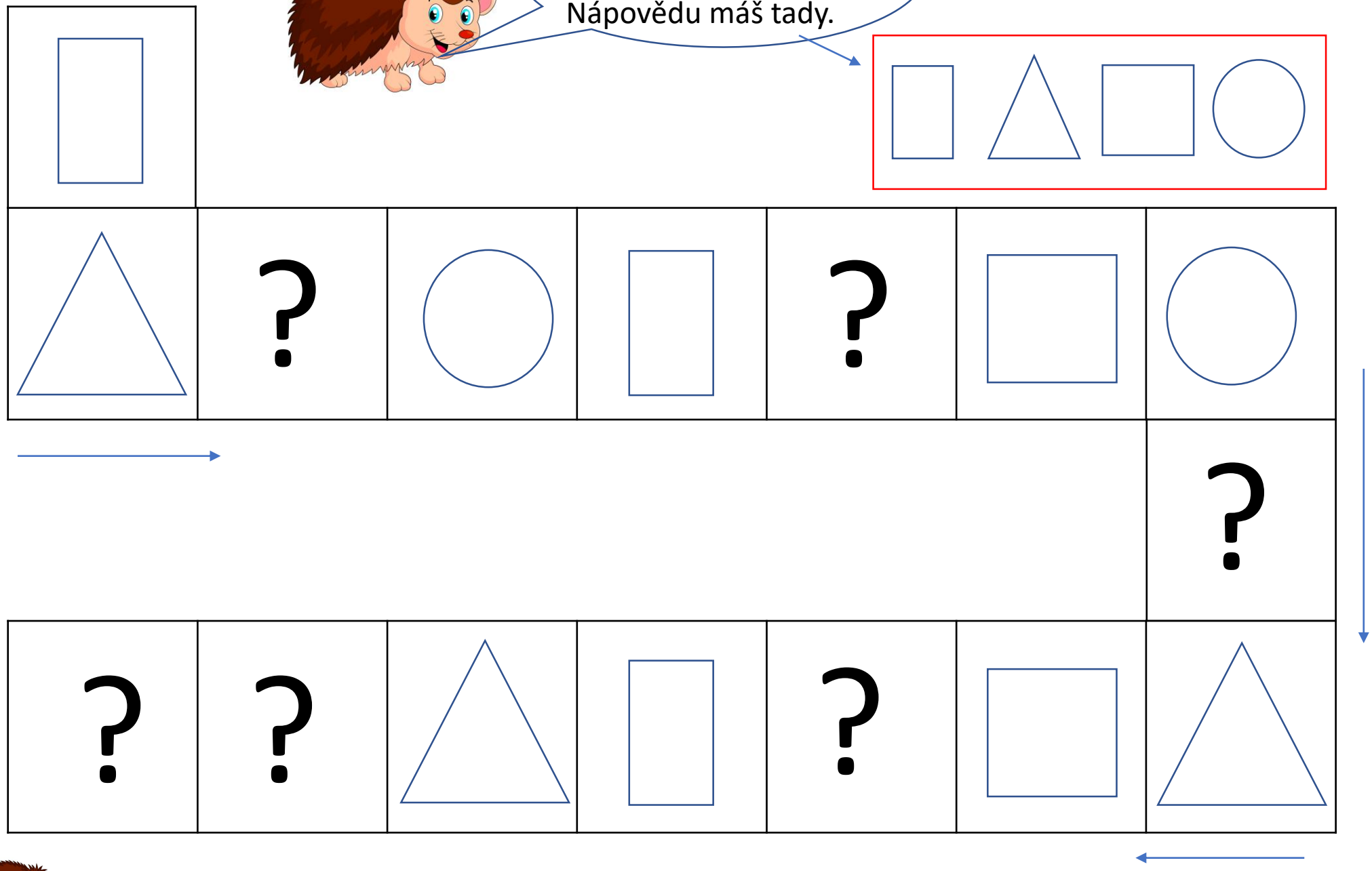

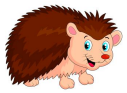

Geometrické tvary k dosazení najdeš na poslední stránce tohoto pracovního listu.

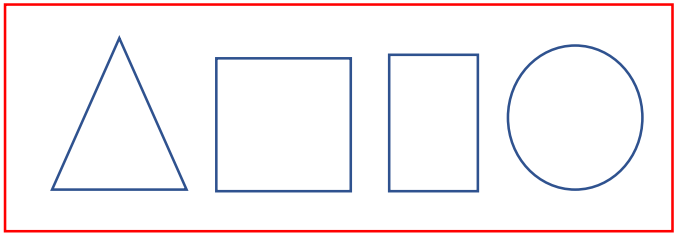

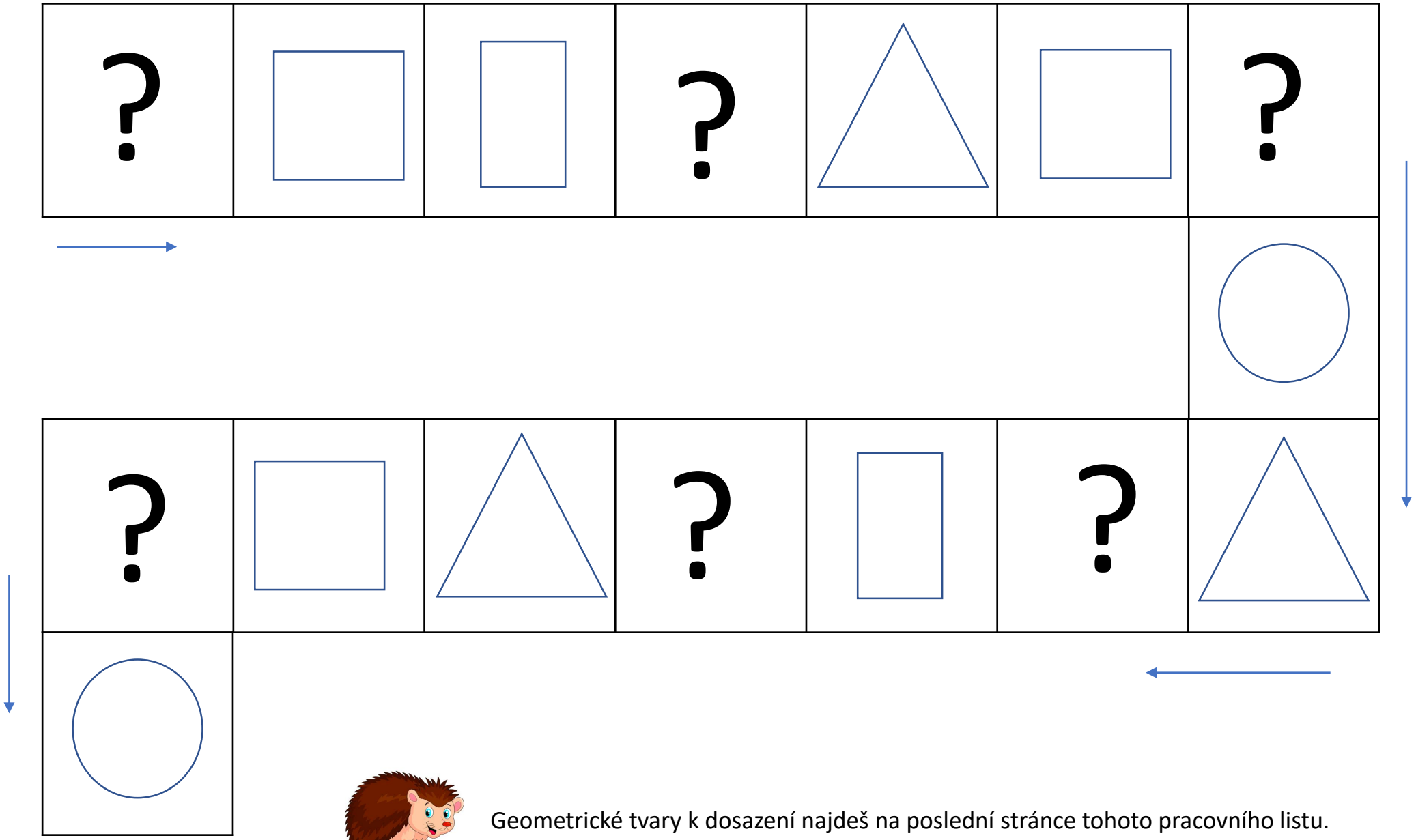

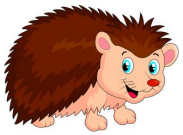

Geometrické tvary k dosazení najdeš na poslední stránce tohoto pracovního listu.

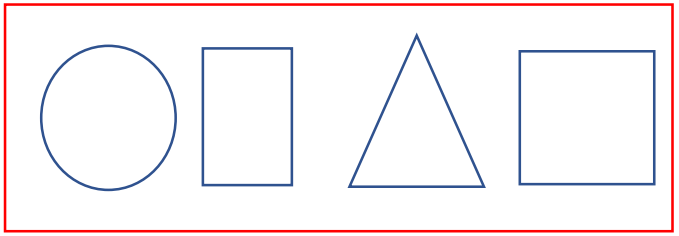

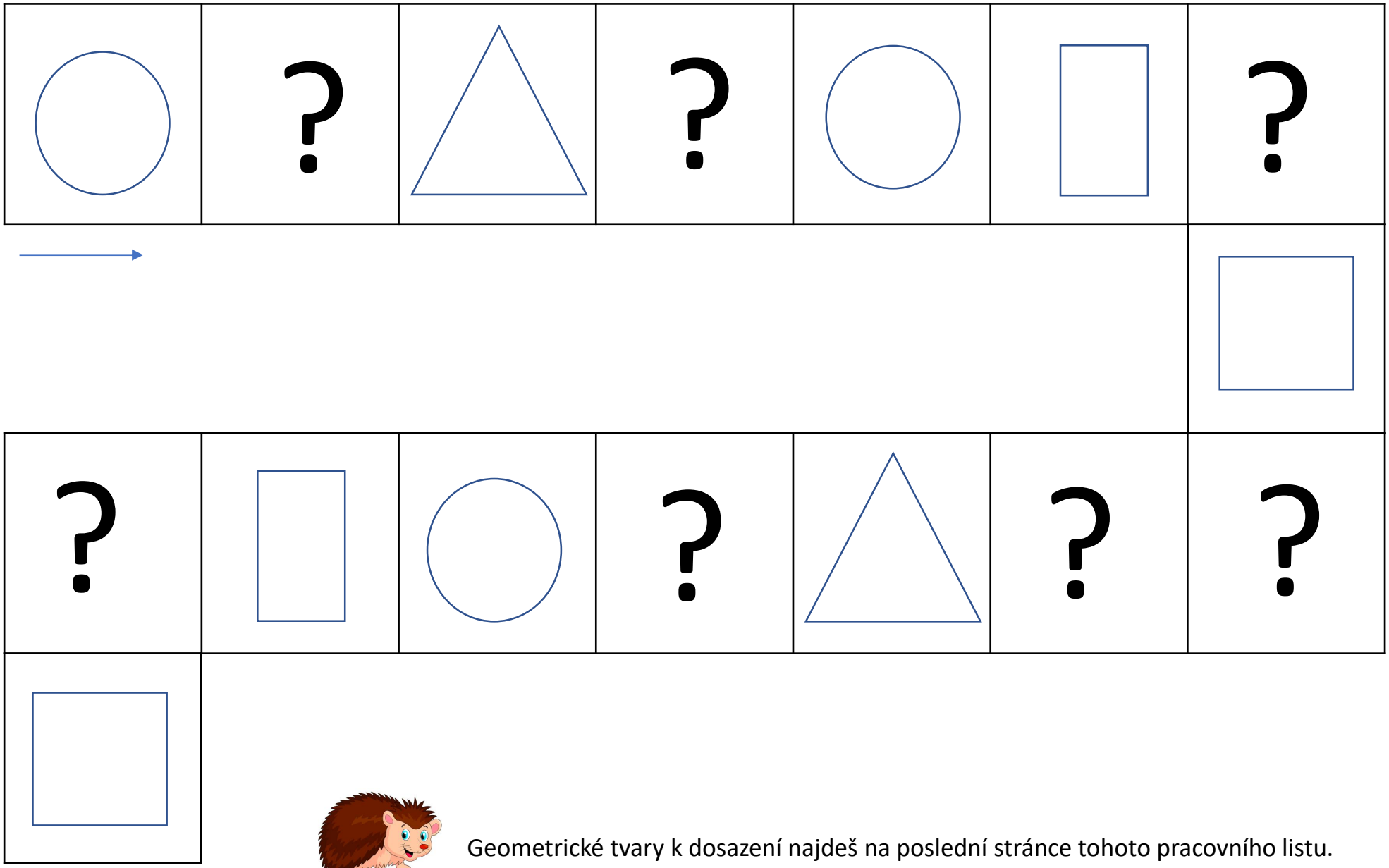

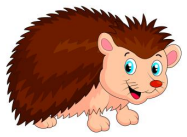

Geometrické tvary k dosazení najdeš na poslední stránce tohoto pracovního listu.

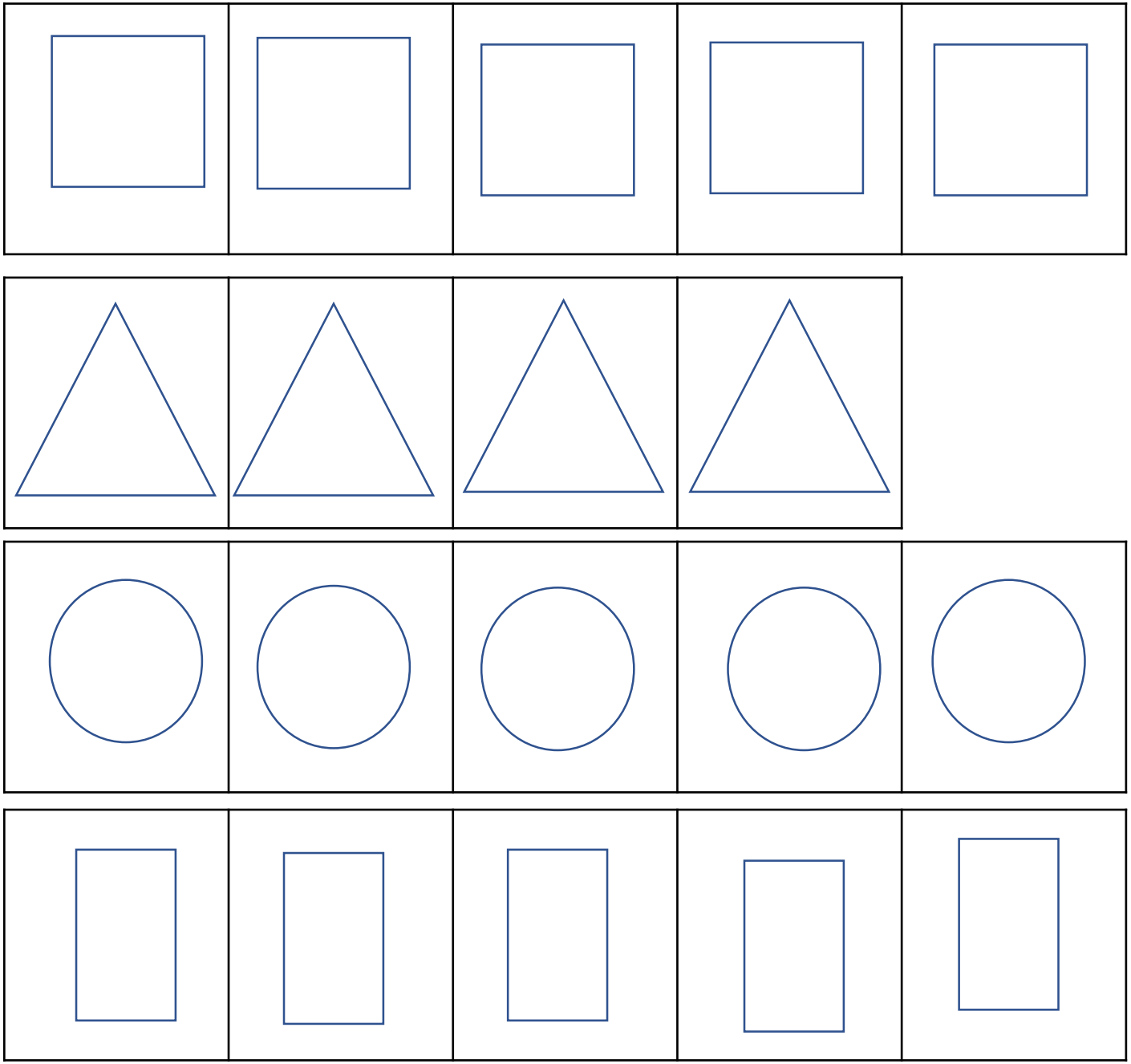